Name: _____ Primary 5-a-day Bronze

2nd March

$35 - 26$

70×2

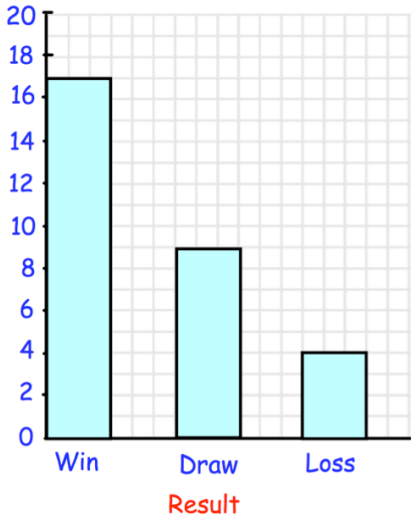

The graph shows a football team's results

How many matches did the team draw?

How many matches did the team play in total?

Sarah has 36 sweets.

She shares them equally between 4 friends.

How many sweets does each friend get?

© Corbettmaths 2017